**FISA DE LUCRU**
**cls. a XI-a ÎP**
PROF. MIOARA STOIA

Identificați modul de **legătură** sau **țeserea** rosturilor şi completați fişa de lucru.

| Nr. crt. | Așezarea cărămizilor în zidărie | Grosimea zidului (în lungimi de cărămidă) | Mod de legătura | Corect/ incorect |
|---|---|---|---|---|
| 1 | 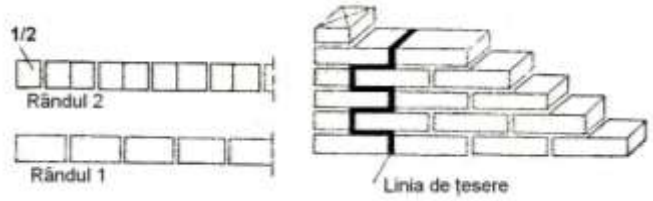 | | | |
| 2 | 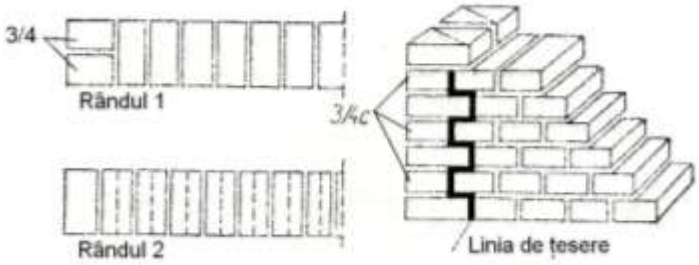 | | | |
| 3 | 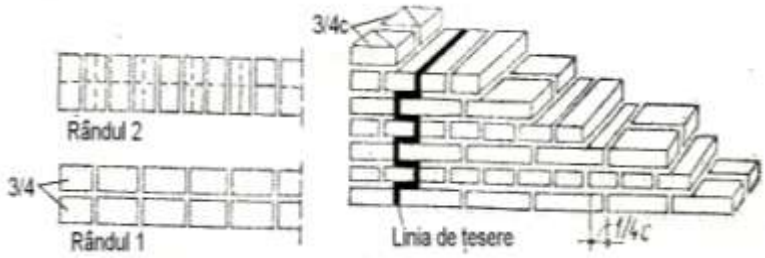 | | | |
| 4 | 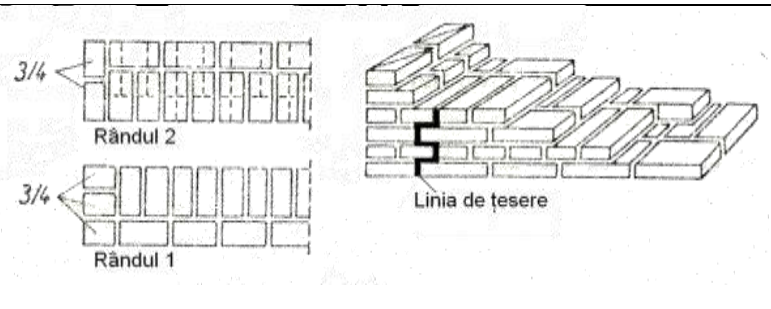 | | | |
| 5 | 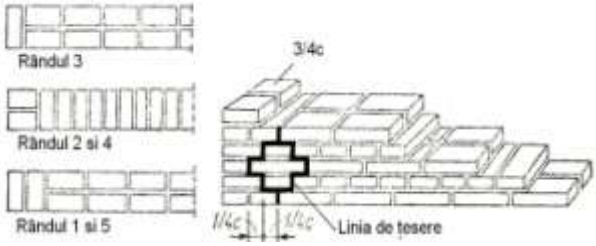 | | | |

**C1 PRECIZEAZA REGULI DE EXECUTIE A ZIDARIEI**